3D Shape Properties Table

Look carefully at the properties of these 3D shapes. Write your results in the table.

3D Shape	Number of Straight Edges	Number of Curved Edges	Number of Vertices	Does it roll?	Does it Stack?
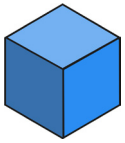 Cube					
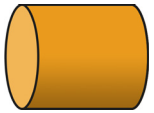 Cylinder					
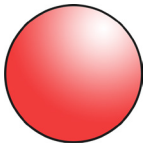 Sphere					
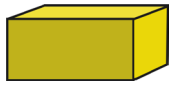 Cuboid					
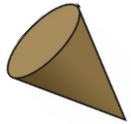 Cone					
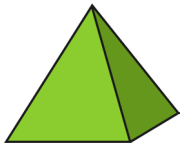 Square-Based Pyramid					

twinkl.co.uk

What do your results tell you about the shapes? _____