Halloween Algebra

Gold

Each symbol has a numerical value. Some of the totals for the symbols are written at the ends of each row and column. Calculate the value of each symbol as well as the missing totals.

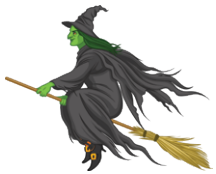	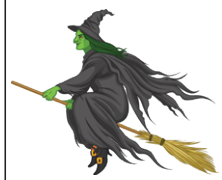	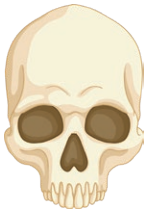	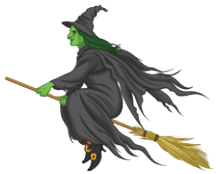	14
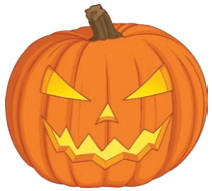	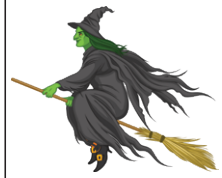	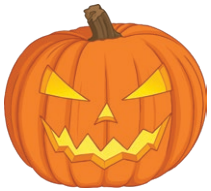	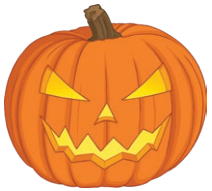	
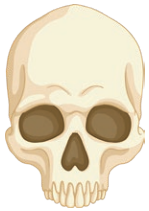	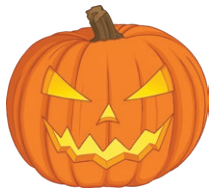	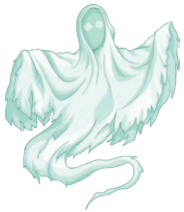	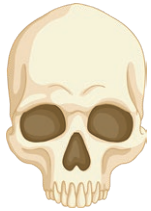	−1
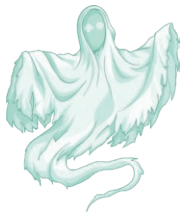	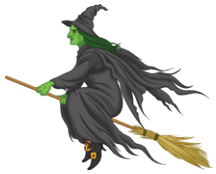	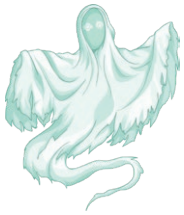	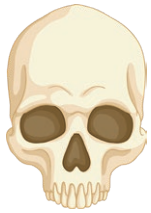	0
	10	−6		

Halloween Algebra

Gold

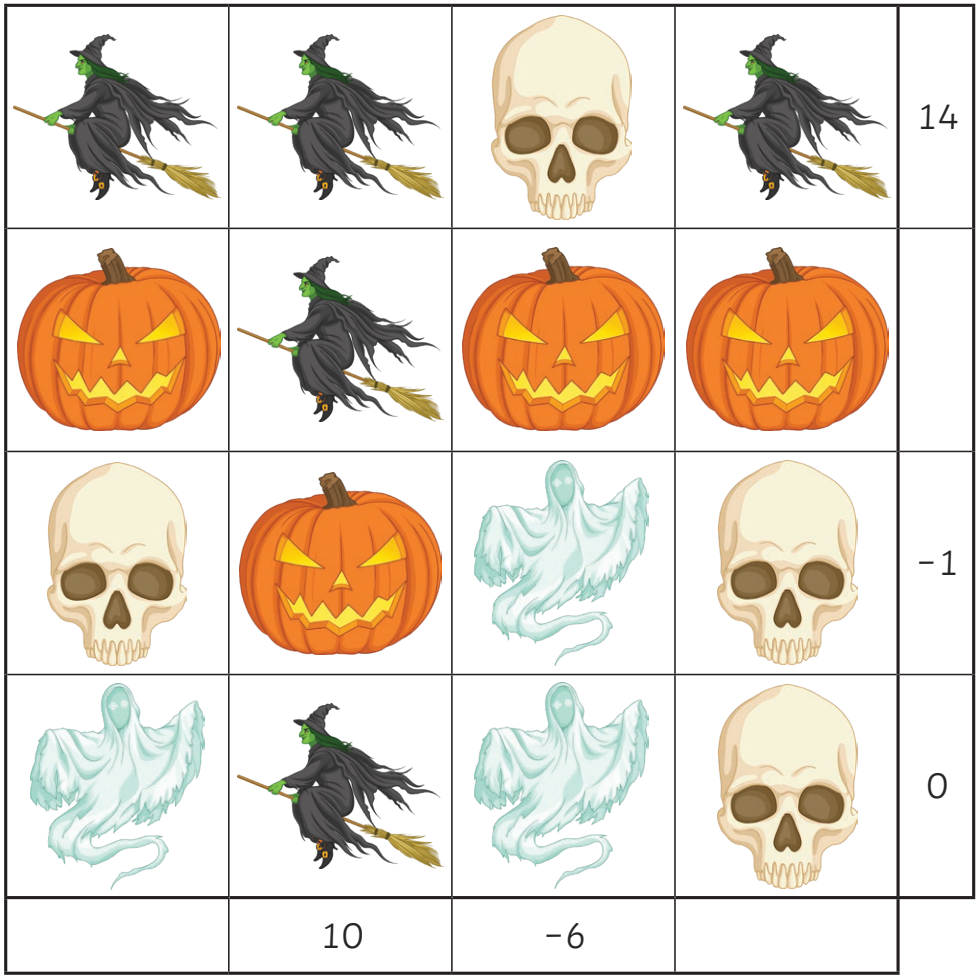

Each symbol has a numerical value. Some of the totals for the symbols are written at the ends of each row and column. Calculate the value of each symbol as well as the missing totals.

Maths

visit twinkl.com

Halloween Algebra **Answers** Gold

Each symbol has a numerical value. Some of the totals for the symbols are written at the ends of each row and column. Calculate the value of each symbol as well as the missing totals.

4	4	2	4	14
−2	4	−2	−2	**−2**
2	−2	−3	2	−1
−3	4	−3	2	0
1	10	−6	**6**	